CLASS -I

SUBJECT- ENVIRONMENTAL SCIENCE(REVISION)

Do revise of the following class work for cycle 4 exam to be conducted in October .

Lesson – means of transport

- Circle the names of means of transport. 2. Give two examples of each.

Lesson – safety habits

- 1.colour the traffic lights and complete the boxes. 2. Fill in the blanks . 3.match the road signs.

Lesson – people who help us.

- 1.match the following . 2. Write down the name of people who help us in proper order.
  3. Question - Answer

SUBJECT – MATHS (REVISION)

Do revise of the following class work for cycle 4 exam to be conducted in October.

1.Circle the bigger number. 2. circle the smaller number. 3. Add the objects. .

4. Make group of 10. 5. Fill in the blanks . 6. Subtraction 7. Addition

8 . word problems 9. Number names (1 to 20).

AUTUMN BREAK HOLIDAY HOMEWORK

(By Gayatri) Class 1

ENGLISH

1.Learn and write colours name.

2. Opposite words and change the gender.

3.learn and write new words,choose the correct answer.

4.use of a,e,i,o,u(5-5words) ,Draw an elephant.

5.Myself (learn and write)

6.Question answer of mittu and the yellow mango and merry go round.

HINDI

1.जानवरों की आवाज़ पहचानों।

2.फल व सब्जियों के नाम लिखो और चित्र चिपकाओ।

3.तुक वाले शब्द लिखो व याद करो।

4.सही शब्द पर गोला लगाओ।

5.प ,र और द से पांच –पांच शब्द लिखों।

6.विलोम शब्द लिखों ,चूहों म्याऊ सो रही है और बन्दर और गिलहरी के प्रश्न -उत्तर लिखो और याद करो।

Class 2

Autumn Home work

Autumn Break

Holiday Homework class II

Math

1. Write roman numbers (1-20)
2. Write and learn table from (1-20)
3. Write number names from (51-100)
4. Do 10 sums of addition ,subtraction , multiplication.
5. Paste the cut outs of following shapes –
6. Rectangle, square, triangle , circle.
7. Revise following topics for cycle Test 4
   Tens & Ones , My funday, Table (2-10) , Number names (1-100), Sums.

EVS

Note – Do EVS homework in scrap book.

1. Paste the Photographs of your family members and write their names.
2. Paste 5 types of leaves and flowers and write their names
3. Paste any 5 article currency notes .
4. Paste 5 types of pulse/ Dal.
5. Revise following chapters for Cycle Test – 4

   Means of transport ,Occupations

हिंदी

1. अर्धवार्षिक परीक्षा के लिए दिया गया सम्पूर्ण कार्य याद करे |
2. मोर के विषय में पांच वाक्य लिखिए
3. 'चौ ' शब्द को जोड़कर पांच नए शब्द बनाइये
4. बुलबुल के विषय में पांच बाते लिखिए
5. बुलबुल,तितली और कली , मीठी सारंगी , दोस्त कि मदद के कठिन शब्द , शब्दार्थ , प्रतिदिन याद करे और लिखो

English

1. Read and write 1 page of text book daily
2. Write an essay by yourself on I want to become a
3. Prepare flash cards on any one of the following topic – (Singular , Plural , Opposite Words)
4. Learn and write 10 words meaning daily with correct spellings ?
5. Read and revise the poems of A smile , Rain , Zoo Manners and Mr. Nobody , only 10 lines
6. 6. Learn and write the name of Animals Sound.

Note 1 Do holiday home work in (3-1) notebook

2 School will reopen on 16-10-2019

Class 3

Autumn Home work

CLASS: 3

SUBJECT: HINDI

1. ‘दिवाली’ पर्व पर 10 वाक्य लिखिये |

2. ‘मेरा विद्यालय’ पर 10 वाक्य लिखिये |

3. अपने प्रधानाचार्य को 2 दिन के अवकाश हेतु प्रार्थना-पत्र लिखिये |

4. निम्नलिखित शब्दों को शुद्ध करके लिखिये-

    बुढीया

    टीपटीपवा

    पंडीत

    कीसान

    मक्खि

    अममा

    मूसलधार

5. निम्नलिखित शब्दों का विपरीत शब्द लिखिये-

    ऊपर

    आकार

    आना

    मूर्ख

    आकाश

6. निम्नलिखित शब्दों के तुकांत शब्द लिखिये-

    गाना

    विचार

    आज

    गाए

    किताब

7. ‘आ’ की मात्रा के स्थान पर ‘ई’ की मात्रा लगाकर नया शब्द बनाइए-

    दादा

    घडा

बल्ला

पापा

Math

1. Fill in the blanks:-

a) 1 year = …… months

b) 1 year = …… days

c) 1 leap year = ….days

d) 1 year = ……weeks

e) 1 week = …… days

f) 1 months = …… days

g) 1 day = …… hours

h) 1 hour = ….minutes

i) 1 minutes = …. Seconds

j) 1 hour = …… seconds

k) 1 km = …… meter

l) 1 meter = cm

m) 1 rupee = …. Paisa

2. Write the name of the shapes and number of corners:-

A) 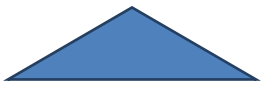

Name ……

Corners……

B) 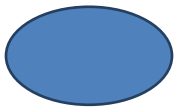

Name ……

Corners……

C) 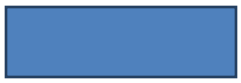

Name ……

Corners……

D) 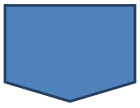

Name ……

Corners……

E) 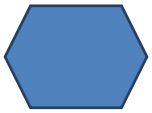

Name ……

Corners……

3. Write the time of the given clocks:-

A) 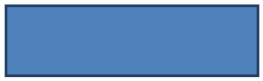

B) 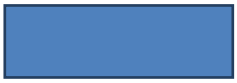

C) 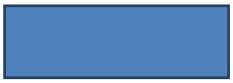

4. Solve

A) 39 + ... = 45

B) 41 + ……. = 60
C) …….. + 59 = 70
D) …… + 71 = 105
E) 21 + 63 = …….
F) 45 + 35 = ……..

5. Write the expanded form of the following:-
   A) 698 =
   B) 546 =
   C) 998 =
   D) 105 =
   E) 903 =

6. Write the short form of the following:-
   A) 600 + 50 + 4 = …….
   B) 800 + 90 + 3 = …….
   C) 400 + 60 + 7 = …….
   D) 900 + 30 + 6 = …….
   E) 700 + 50 + 2 = …….

7. Solve the following word problems:-
   A) Ajay cooked chapatti in 25 minutes and dal in 15minutes. How much time he need to cook all the food?

   B) The length of Indu's pencil is 15 cm and sumit pencil is 7 cm. Whose pencil is longer and by how much?

8. OCTOBER 2019

SUN	MON	TUE	WED	THU	FRI	SAT
		1	2	3	4	5
6	7	8	9	10	11	12
13	14	15	16	17	18	19
20	21	22	23	24	25	26
27	28	29	30	31		

Answer the following questions:-

A) Color all the Sunday in red.
B) How many Thursday are there in the month of October?
C) On which day the month starts?
D) On which day the month ends?
E) Color all the Friday in yellow?
F) How many days are there in the month October?

English

1. Write one page handwriting daily
2. Learn and write leave application for one day.
3. Write a paragraph on " My school " and learn it .
4. Write a short paragraph " The little Butterfly " and learn it .
5. Learn question and their answer from the lesson "Good Morning " to lesson "Trains "
6. Learn all exercise with spelling from lesson 1 to lesson 10
7. Learn all answers seen passage and unseen passage .

Q.1 Answer the following questions and learn them:

(i) Where does chotu lives and why ?

(ii) Write any five sources of water.

(iii) Name the animals other than birds which can fly?

(iv) What does Appu like to eat?

(v) Name some raw and some cooked food items you like to eat.

(vi) When do you decorate your house?

(vii) When we are blind folded, how can we recognise others ?

(viii) How did Appu know that banana tree need water?

(ix) Write food items prepared by RICE and WHEAT.

(x) Write any five means of transport.

EVS

Do following questions (2,3,4) on A4 size sheet.

Q .2. Draw the picture of a plant and label it's parts.

Q.3. Write name of any six utensils and their uses.

Q.4 Draw sense organs and write their functions.

Q.5 Give your answer in one word:

(i) A person who mends your shoes.....

(ii) Colour your stick used by blind person.....

(iii) Name of plant that Ammu held.....

(iv) A bird with red beak and likes to eat chilli.....

(v) An animal which can hop.....

Sub- Computer

1. Make a neat and clean diagram of computer
2. Write down steps how we can start a computer?
3. Write down steps how we can shut down a computer ?
4. Write down 5 computer devices name?
5. write down 3 tools of ms paint

Class 4

Autumn Home work

SUBJECT-MATHEMATICS

Q1.Draw :

a) A jaali
b) Side view of a car
c) Any 5 circular objects

Q2. Convert –

a) 5hours into minutes
b) 73 kg 650 g into g
c) 15 weeks into days
d) 73 litres into ml

Q3. Multiply by split method-

a) 63 x 87 b) 152 x 45

Q4. Draw clocks and show the given time:

a) 2:45 b) 8:15

Q5. Learn tables from 2 to 15 and half yearly syllabus.

Q6.

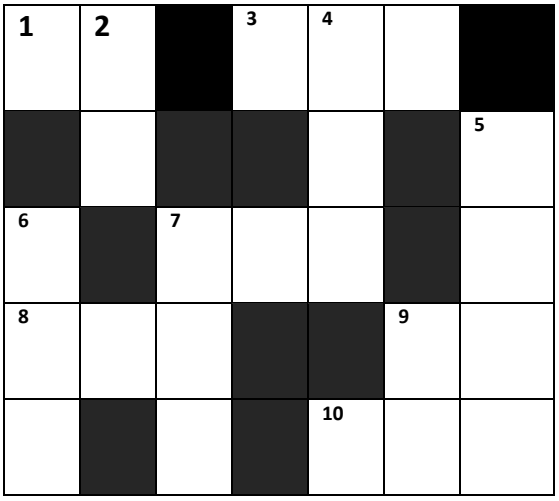

Solve the crossword:

ACROSS

1)15X3
3)682+188
7)257X2
8)325+275
10)15X15

DOWN

2)14+45
4)1000 - 216
5)157X25
6)94+74
7)2000-1500
9)14X3

Holiday Home Work

Date
Page

English - class IV

Q1 Write a short note on Dussehra Holidays.

Q2 Write 5 lines on famous Personalities

Q3 Make 2 stick puppet of pet animals.

Q4 Fill in the blanks using or, and, but.

1) The music was loud ___ fast.
2) Would you rather have a milkshake ___ an ice-cream?
3) Rani practised the song very well ___ she could not win a prize.

Q5 Add 'ly' to the words and write.

1) Careful
2) Fluent
3) Graceful
4) Recent
5) Quickly

Q6 Learn all the Syllabus for Half yearly exam.

EVS

1. Draw the following pictures –

Madhubani painting ,two flowers, 2 vehicles, a flower showing all its parts, your family tree.

2. Write 2 differences between –

a) Tunnel and bridge

b)Ship and boat

3.Write 5 sentences on the following –

a) Any game which you like most.

b)Causes of river water pollution.

4. Write 1 slogan on each- Cleanliness , Save water

5 .Locate on an Indian political map –

Jammu and Kashmir, Punjab, Uttarakhand, Himachal Pradesh,Madhya Pradesh, Uttar Pradeh, Rajasthan, Gujrat, Bihar, Goa, Kerala

6.Revise and prepare for the half yearly exams from lesson 1 to lesson 13

PROJECT – Dry any 2 flowers and paste in your scrap book.

विषय – हिंदी

1. प्राचार्य के नाम दो दिन के अवकाश हेतु प्रार्थना पत्र लिखो
2. अपने प्रिय खेल अनुच्छेद लिखो |
3. अकाल से पीड़ित लोगों कि मदद आप किस प्रकार करेंगे ?पांच वाक्या लिखो |
4. नुक्ता वाले पांच शब्द लिखो |
5. 'ओ 'कि मात्रा वाले 5 शब्द लिखो |
6. पाठ एक से सात तक के सभी पाठों को)कक्षाकार्य (याद करके लिखित अभ्यास करो |
7. अर्धवार्षिक परीक्षा कि तैयारी के लिए कराया गया पुनरावृत्ति कार्य याद करके लिखित अभ्यास करो |
8. चंद्रबिंदु वाले पांच शब्द लिखो |

Sub- Computer

1. Make a neat and clean diagram of computer
2. Write down all computer generation.
3. What are the types of computers? Write about them.
4. Write down 3 tools of ms paint.
5. Write 5 short cut keys of ms word with their usage

Class 5

Autumn Home work

MATHS CLASS V

AUTUMN BREAK HOLIDAY HOMEWORK

Q1 Complete the pattern

(a) AA,BB,CC, _____,_____,_____
(b) AB,BC, CD,_____,_____,_____
(c) 1,12,123,_____,_____,_____
(d) 11,22 ,33 ,____,_____,_____

Q2Write the multiples of the following

(1) Multiples of 3

(2) Multiples of 6

(3) Multiples of 7

(4) Multiples of 8

(5) Write the first two common multiples of 3 and 6

(6) Write the first two common multiples of 5 and 10

Q3Draw following angles

1) 30^0
2) 60^0
3) 45^0
4) 110^0

Q4. Write the factors of the following

(1)24 (2)36 (3)18 (4)30

Now find

(1) Common factors of 24 and 36

(2) Common factors of 18 and 30

(3) Common factors of 20 and 30

Q5. Write all the prime numbers between

1) 11 to 20
2) 21 to 30
3) 1 to 10

Q6. Find the perimeter and area of the following figure

(1)

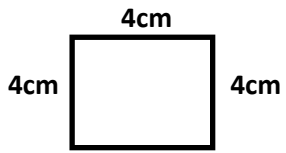

(2)

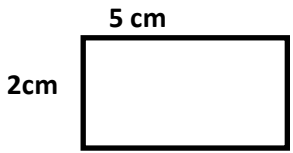

(3)

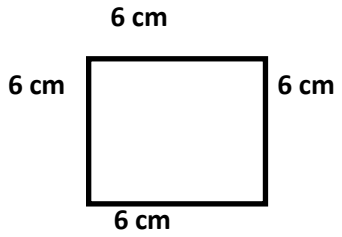

(4)

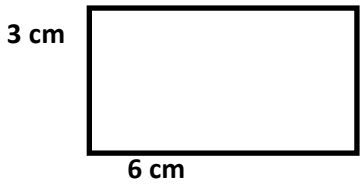

Q7. Find the perimeter and area of the following figure

(1)A square with side 7 cm

(2) A rectangle with length 9cm and width 4 cm

Q8. Find the perimeter of the figure

(1)

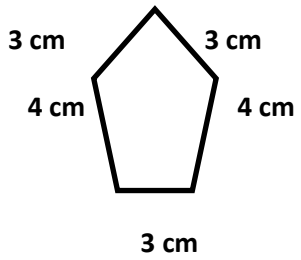

(2)

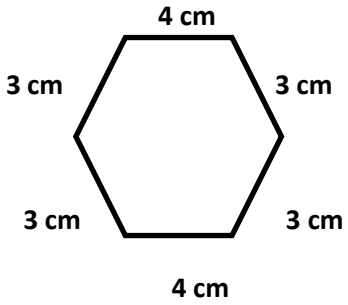

Q9.

(a) Write the multiples of 4and 6 and also write any two common multiples of both

(b) Write the multiples of 2and 3 and also write any two common multiples of both

Q10. Complete the factor tree

(i)

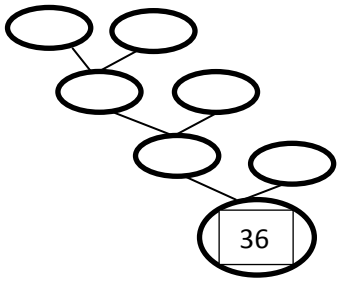

(ii)

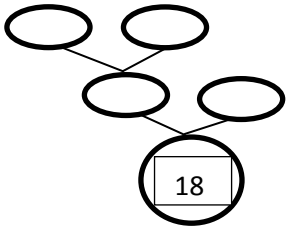

Q11.

(i) Write even numbers between 10 to 20.

(ii) Write even numbers between 40 to 50.

Q12. If measurement of right angle is 90

(a) Than 1/3 of right angle is _____
(b) Than 1/4 of right angle is _____

Q13. Simplify into lowest form

(a) 6/12 (b) 24/48

Q14. Write the numbers which are multiple of both 2 and 4?

8,____,_____

Q15. Write the numbers which are multiple of both 6 and 12?

24,____,_____

विषय – हिंदी

1. बाढ़ पीड़ितों की आप कैसे मदद कर सकते हैं |कम से कम पांच वक्या लिखो|

2. 'स्वक्छता 'अभिमान पर पांच वाक्य लिखिए |

3. रक्षाबंधन त्यौहार पर पांच वाक्य लिखिए |

4. कंप्यूटर के क्या – क्या उपयोग हो सकते है |कम से कम 5 उपयोग लिखिए |

5. दस शब्द नुक्ता (.)वाले लिखो |

6. दस शब्द चंद्र बिंदु वाले लिखो |

7. 'ट 'वर्ण से शुरू होने वाले 10 शब्द लिखो |

8. दस शब्द विशेषण के लिखो |

9. अर्धवार्षिक परीक्षा की तैयारी के लिए पाठ से पाठ तक सारा लिखित कार्य याद करो

SUBJECT: ENGLISH

Ques: 1 – Do one page English writing daily.

Ques: 2 – Fill with the correct word:

1. I _____money, so I will help you. (Has/Have)
2. The runners were _____to the starting point. (Taking/Taken)
3. He could not come because he has _____sick. (Fall/Fallen)
4. I have _____some of the customs of India. (Learned/Learnt)
5. _____is injurious to health. (Smoked/Smoking)
6. This big jar has been in our family _____many years. (For/Since)
7. We should stop him from _____on the road. (Running/Run)
8. I was frightened _____curious. (And/Because)

Ques: 3 – Fill in the blanks to make meaningful words-

1. S_va_es
2. B_rr_l

3. S_hed_le
4. Cr_i_ng
5. S_ir_
6. Co_te_ts
7. S_ak_d
8. Ar_an_

Ques: 4 – Write a letter to your friend in another city telling him/her about activities/events in your school making use of the given hints.
(Joining, After, Start, School, Football match, Excited, Environment)

Ques: 5 – You are Arun/Shivani, house captain. Write a notice about a cricket match in your school in not more than 50 words.

Ques: 6 – Write the full form of-

1. She'll - _____
2. Don't - _____
3. Shouldn't - _____
4. Willn't - _____

Ques: 7 – Answer the following questions from the text book-

1. What were the strange things about the man on the mountain?
2. What do you think Munna felt when his brother was so strict with him? Why was bhaiya strict with him?
3. What made Robinson think that the print on the ground was a footprint?
4. Why did the Geese cry, "help,help"?

Ques: 8 – Write the forms of verb-

First form	Second form	Third form
Begin	_____	_____
Break	_____	_____
Catch	_____	_____
Come	_____	_____
Do	_____	_____
Learn	_____	_____
Feel	_____	_____
Cut	_____	_____

SUB-EVS

Q.1) Answer the following questions and learn them.

I. **Write the name of four water bodies?**
II. **Write four things which can sink in water?**

III. What do you see on the packets of the food, when you buy it from the market?
IV. What are the food items that give us energy?
V. What is stepwell(bavadi)? Draw picture of stepwell.
VI. What are the tools needed for climbing mountains?
VII. Why did Bachhendri pal puts up the Indian flag on the peak?
VIII. Name the disease caused by loss of hemoglobin.
IX. Name two historical places and where they are situated?
X. What are the two symptoms of dengue?

Q.2)Write two slogans on "SAVE WATER" by the use of coloured pen.

Q.3)Draw the life cycle of mosquito and label it and colour it.

Q.4) Paste a clinical pathology report and answer the questions –

a)Name of the patient _____
b) Age _____
c) Sex _____
d) Diagnosis _____
e) Hemoglobin _____

Q.5) Locate the given states in the map of india by shading the states with different coloures-

i. **Telengana**
ii. **Bihar**
iii. **Uttrakhand**
iv. **Uttar Pradesh**
v. **Rajasthan**
vi. **Maharastra**

Sub- Computer

6. Write down all computer generation.
7. Write steps to open ms paint.
8. Write steps to open ms word.
9. Make a neat and clean diagram of computer
10. Write 5 short cut keys of ms word with their usage